Year 5 and 6 Shapes and Graphs

Q1. Draw in the line(s) of symmetry for the following shapes:

(a) 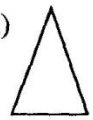

(b) 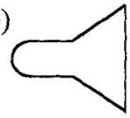

(c) 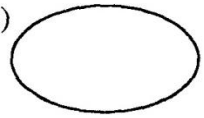

Q2. Copy the following and draw the reflection in the mirror line shown:

(a) 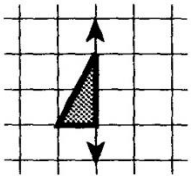

(b) 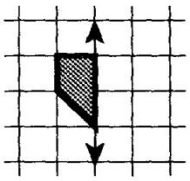

(c) 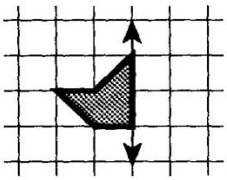

Q3. Translate each of the following flags by the amounts shown:

(a) 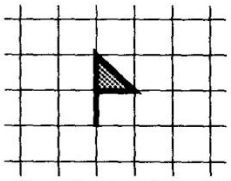

2 units to the right

(b) 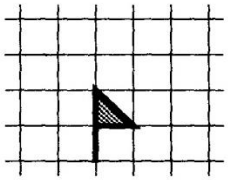

2 units up

(c) 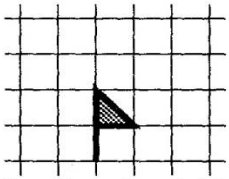

2 units to the right and 1 unit up

Q4. Rotate the flag around the point by the amounts shown:

(a) 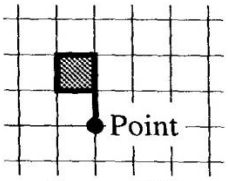

Rotate 90°

(b) 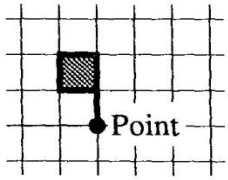

Rotate 180°

(c) 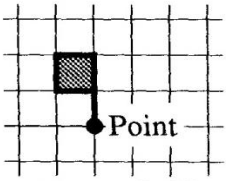

Rotate 270°

Q5. Which of the following figures have rotational symmetry?

(a) 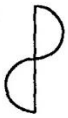

(b) 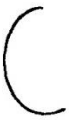

(c) 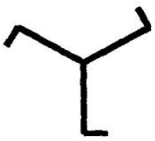

(d) 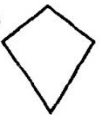

(e) 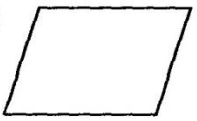

(f) 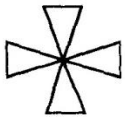